Answers

- What numbers are the arrows pointing to?

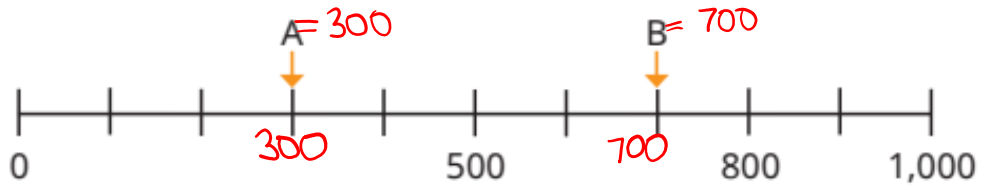

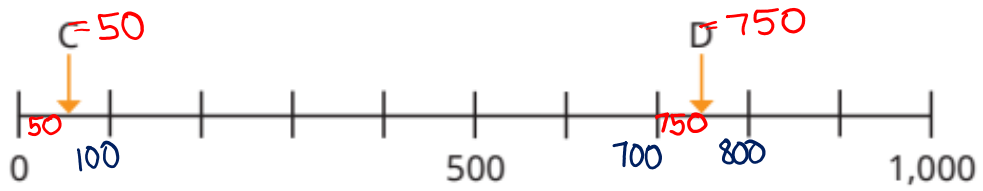

- Label 200 and 750 on the number line.

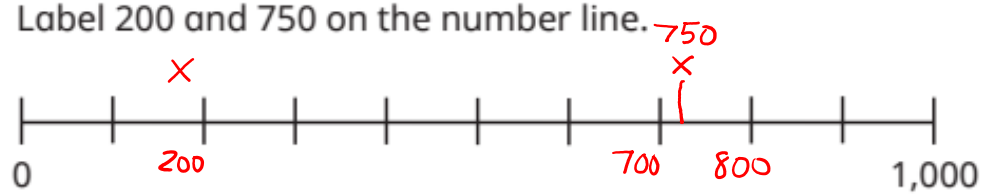

- Label 680 on the number line.

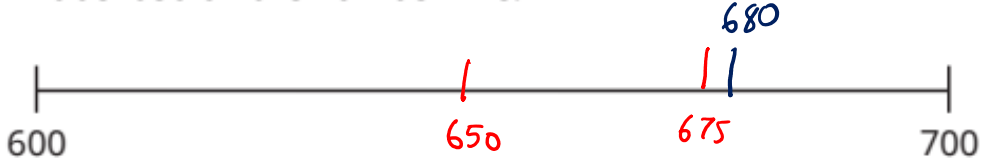

- Complete the sentences for each number line.

Label the number lines.

A

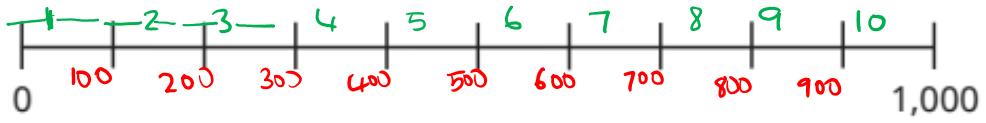

B

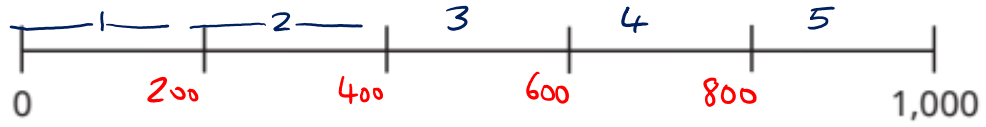

The difference in value between the start and the end of the number line is 1000

A There are 10 intervals.

1000 ÷ 10 = 100

B There are 5 intervals.

1000 ÷ 5 = 200

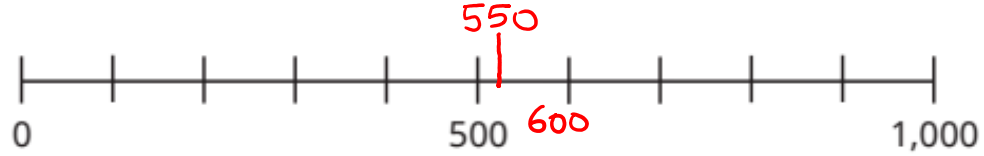

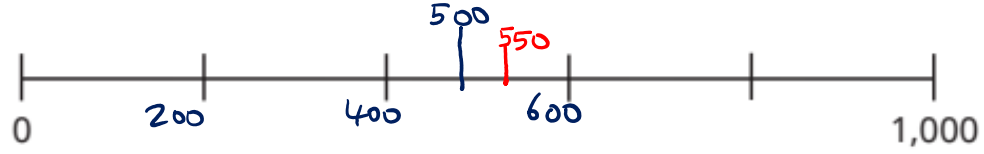

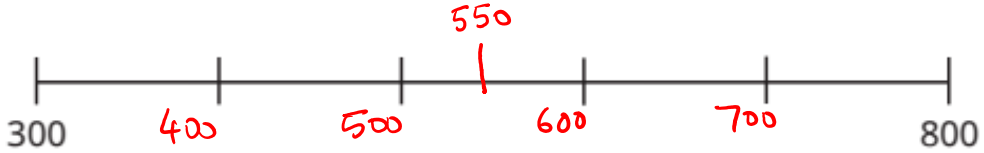

- Draw an arrow to show the position of 550 on each number line.

e?

Answers

Challenge 1

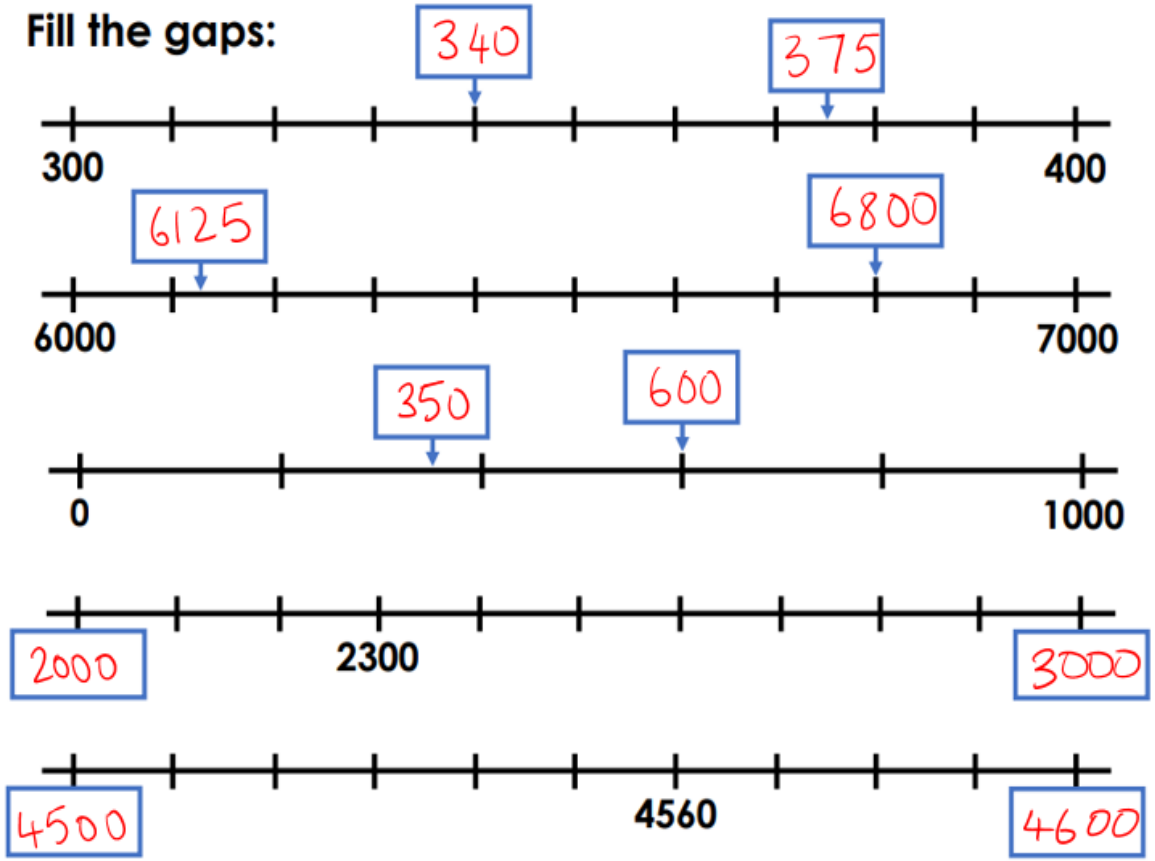

Fill the gaps:

Challenge 2

Different Ways

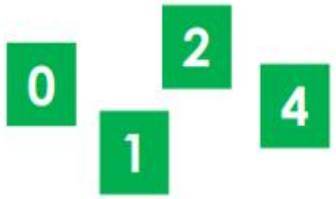

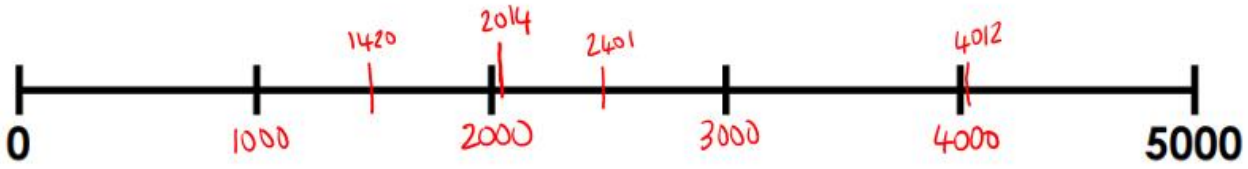

Make different **4-digit numbers** using the digits **0, 1, 2 and 4**. Position your numbers accurately on the number line.

1024	2014 ✓	4012 ✓
1042	2041	4021
1204	2140	4120
1240	2104	4102
1402	2410 ✓	4201
1420 ✓	2401	4210